Measure Length (2)

1.

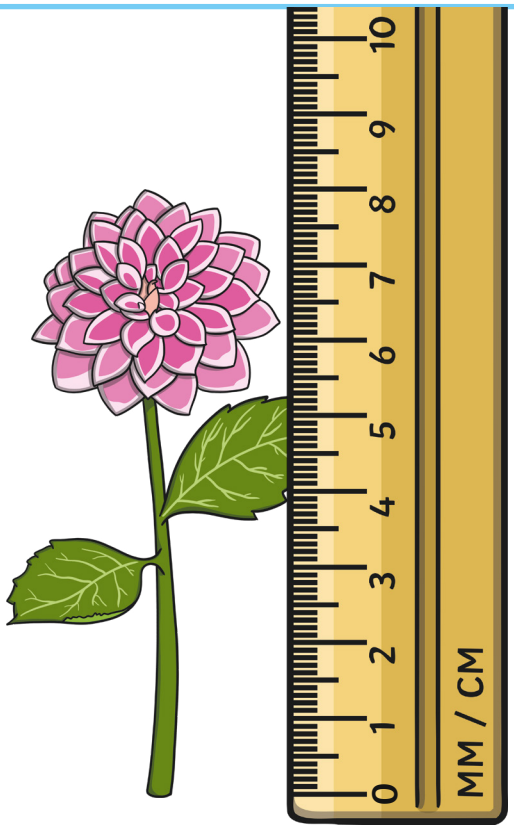

How tall is the flower?

   ☐ cm

2.

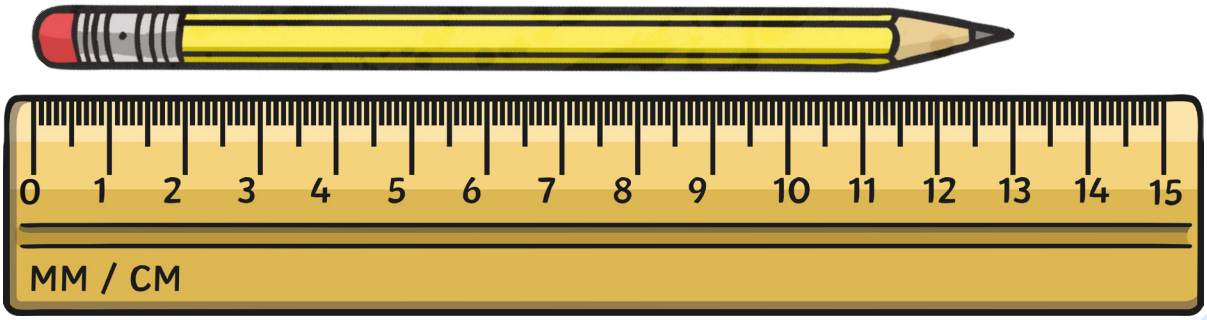

How long is the pencil?

   ☐ cm

3.

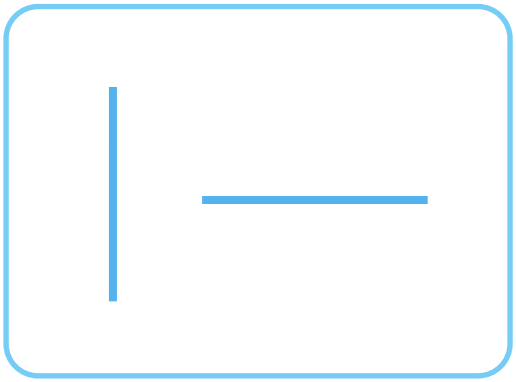

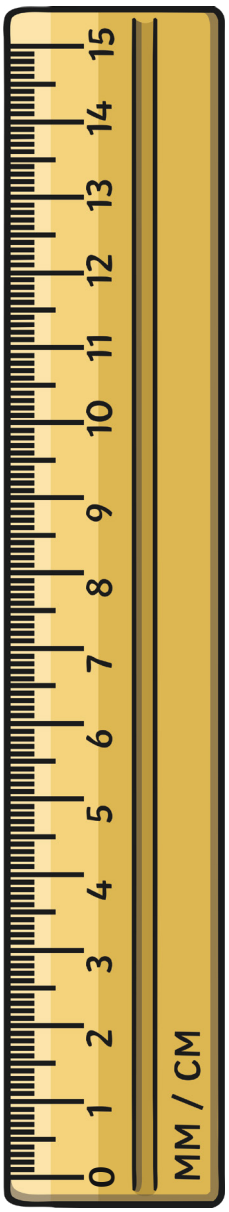

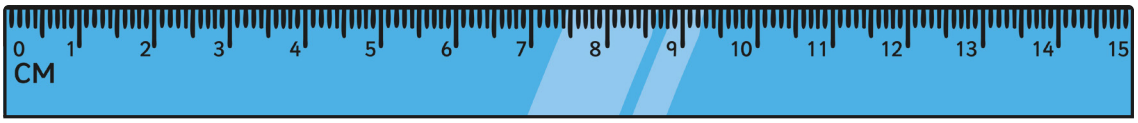

Drag a line to show where you would start to measure on these rulers.

4.

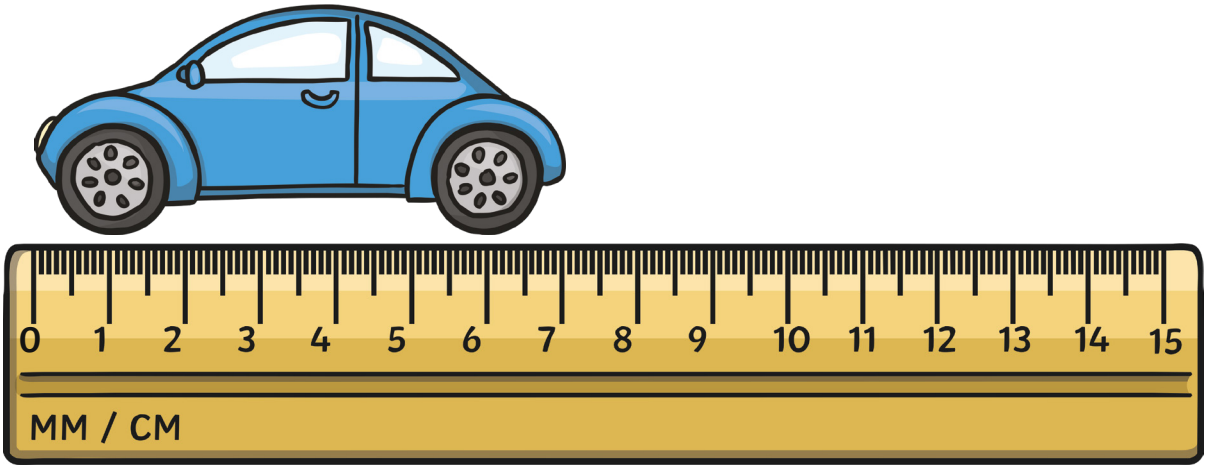

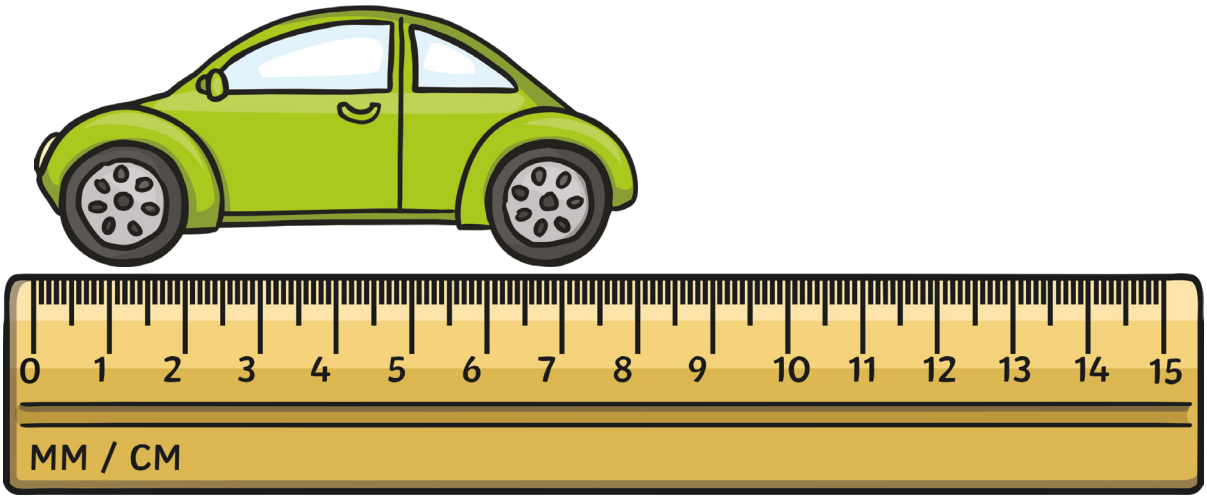

Complete the sentences.

The blue car is ____ cm long. It is ____ than the green car.

The green car is ____ cm long. It is ____ than the blue car.

5.

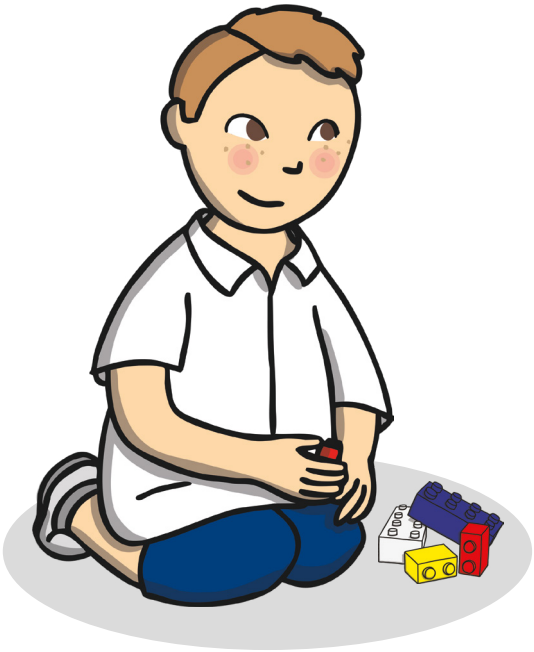

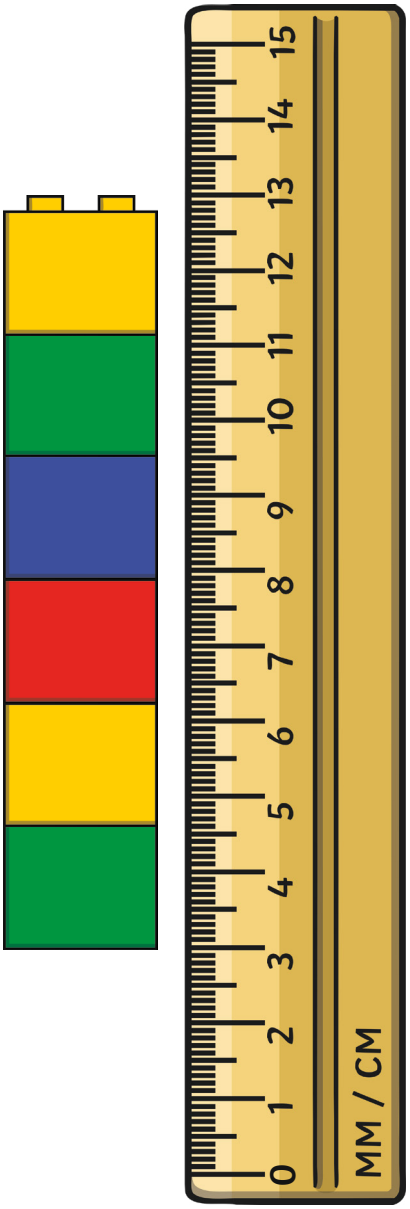

Bert is measuring a tower he made using building bricks and he says, "It measures 13cm."

Is he right?

How tall is his tower? It is cm tall.

Explain how you know.

6.

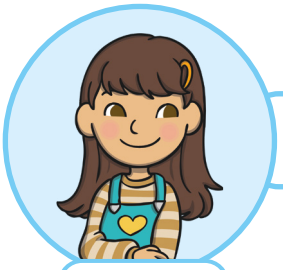

Abbie

Select the correct answer from the drop-down boxes.

"My ribbon is not the longest."

"My ribbon is not the shortest."

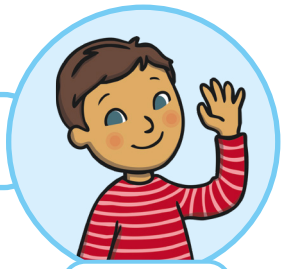

Ben

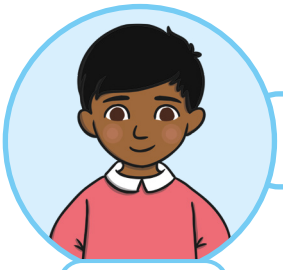

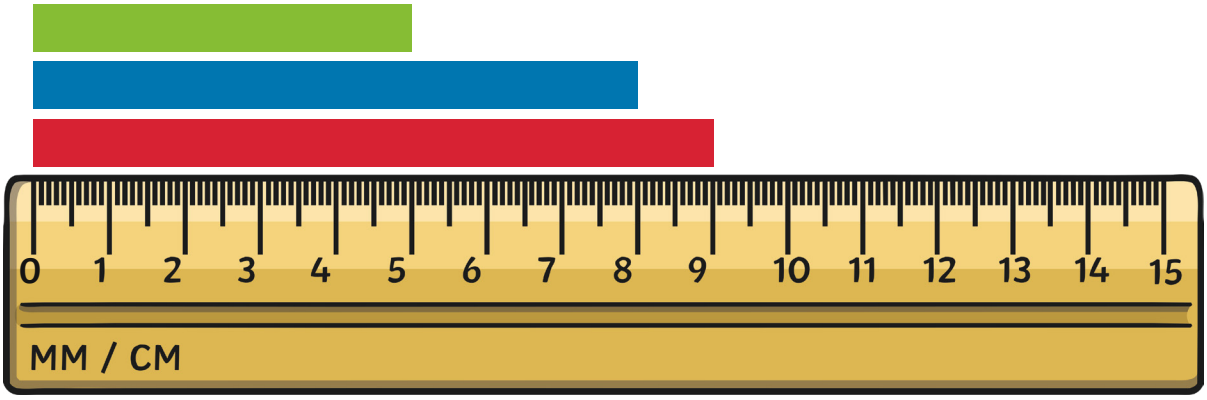

Hari

"My ribbon is longer than Ben's."

Ben's ribbon is _____ .

Abbie's ribbon is _____ .

Hari's ribbon is _____ .